The Listening Ladybird **Addition**

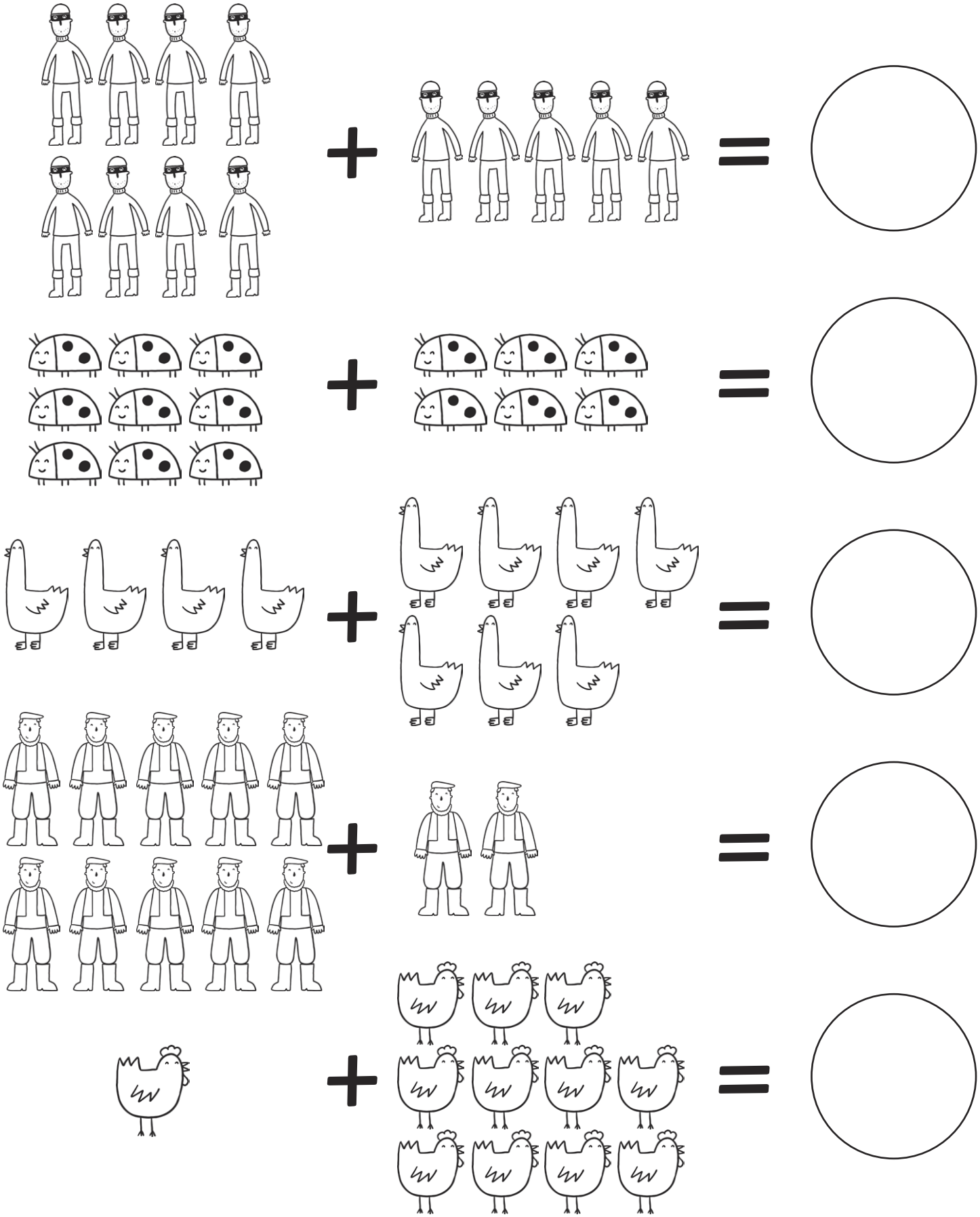

Write the answers in the circles.

The Listening Ladybird **Addition**

Write the answers in the circles.

12 + 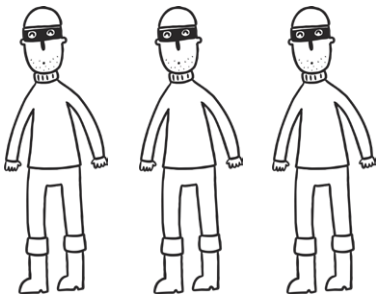 = ◯

13 + 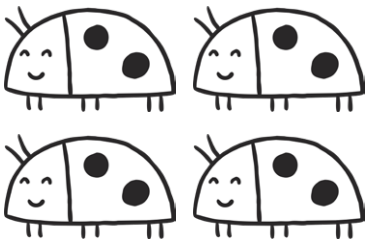 = ◯

15 + 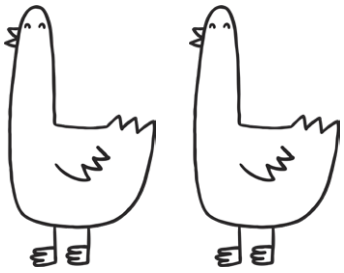 = ◯

18 + 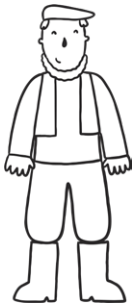 = ◯

14 + 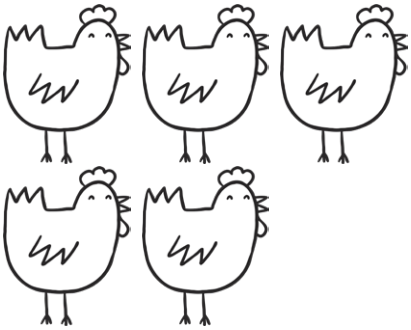 = ◯

The Listening Ladybird **Addition**

Write the answers in the circles and the completed number sentence on the line.

11 + 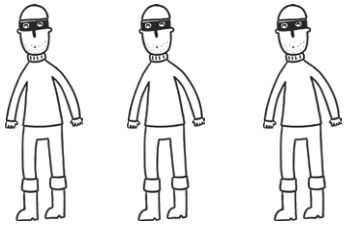 + 6 = ◯

7 + 12 + ◯ = 20

◯ + 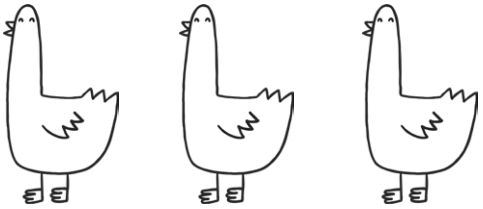 = 14

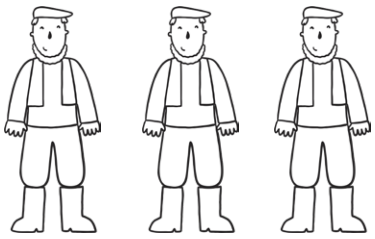 + ◯ + 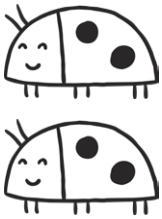 = 14

11 + 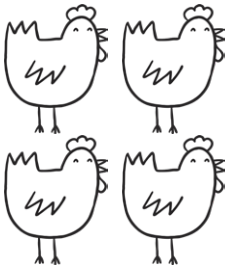 + 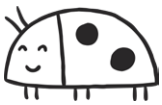 = ◯