Friday : Telling the time with Roamn Numerals

This week we are going to revisit Roman Numerals.
Remember to read the questions carefully, what is it asking you to do?

Use this labelled clock to help you work out the answers.

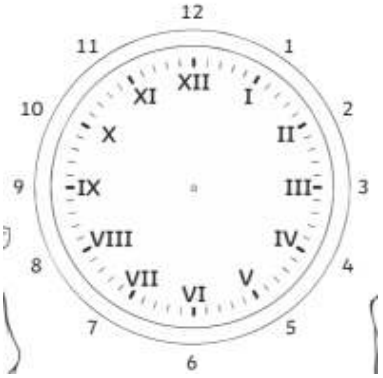

a)

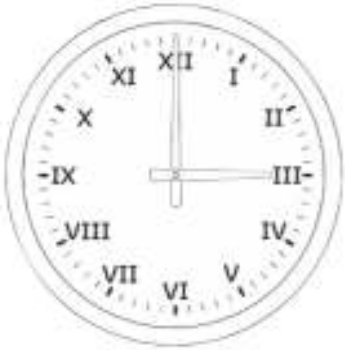

b)

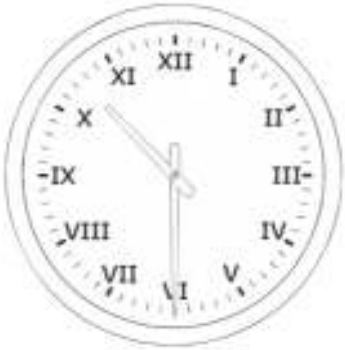

c)

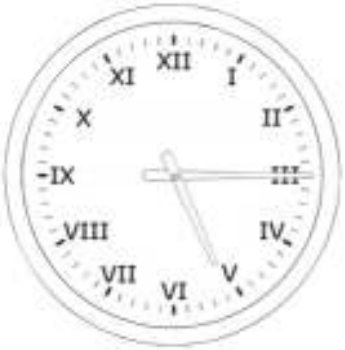

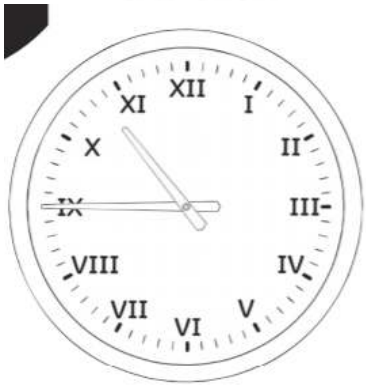

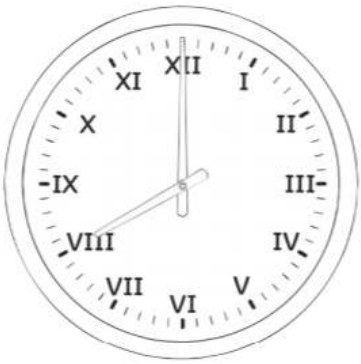

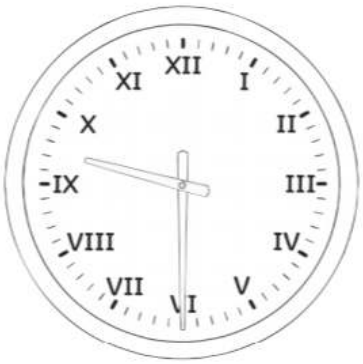

g)

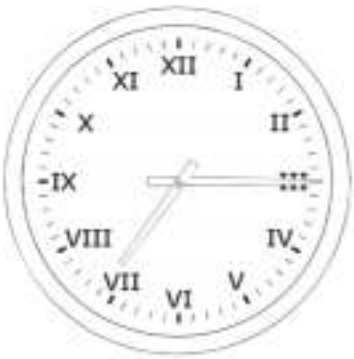

h)

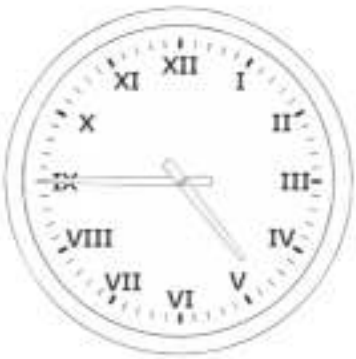

i)

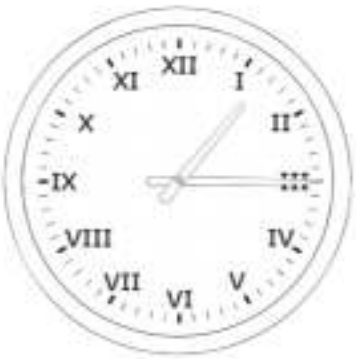