Thursday. Check your change!

For this activity you have to check the change the shop keeper has given you. Is it the correct amount or have they made a mistake? How much change should you have?

You buy	You pay	Your change	Correct or incorrect?	Correct change required
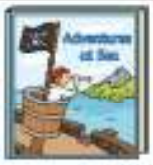 £2.99	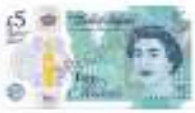	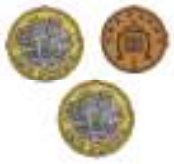		
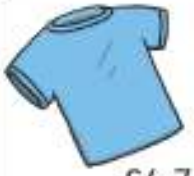 £4.75	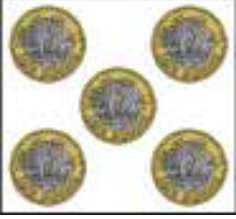	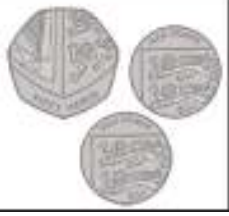		
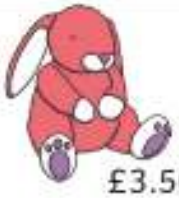 £3.50	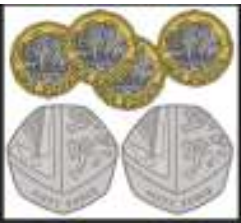	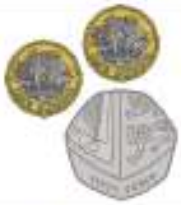		
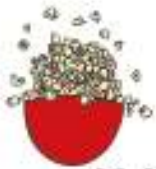 £3.25	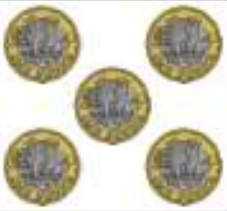	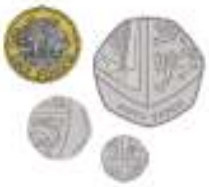		
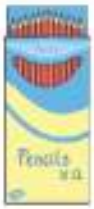 £3.15	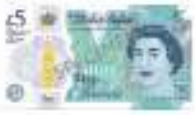	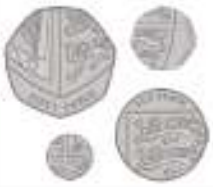		
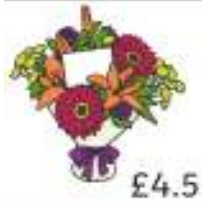 £4.55	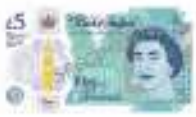	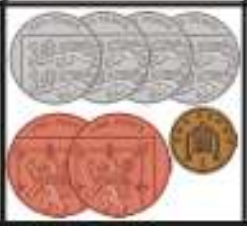		